AB 1

Muster

Name:

1 Setze die Muster fort.

a

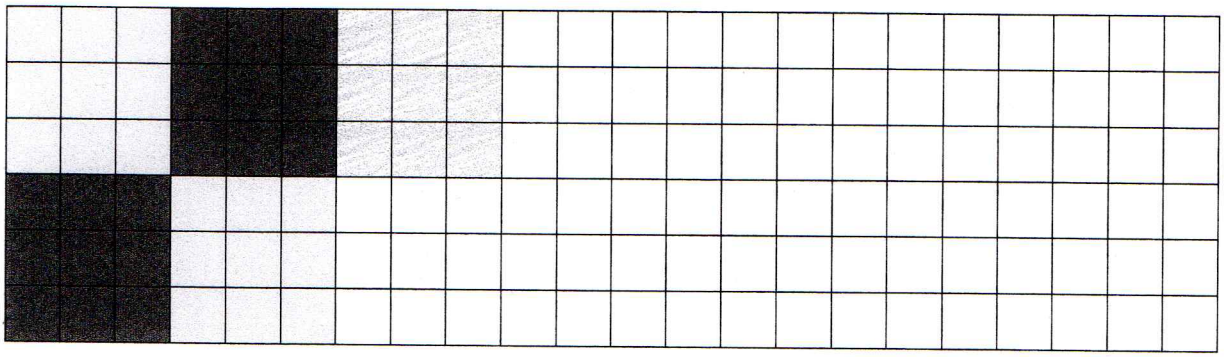

b

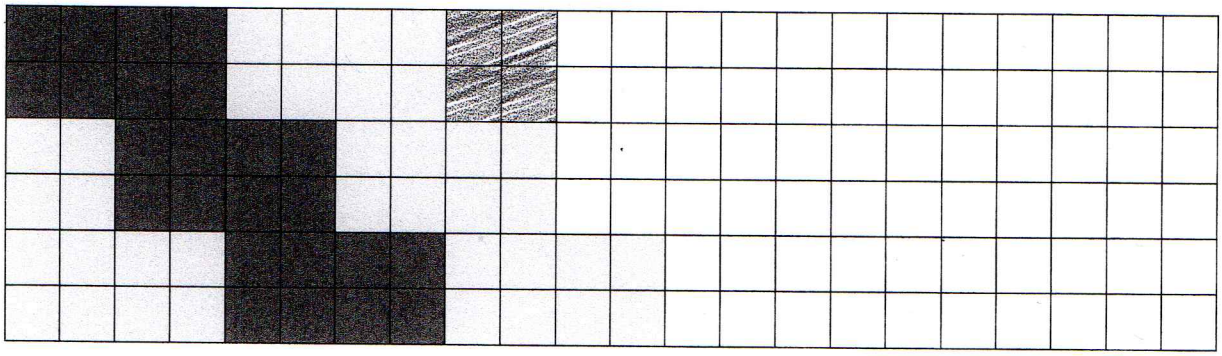

c

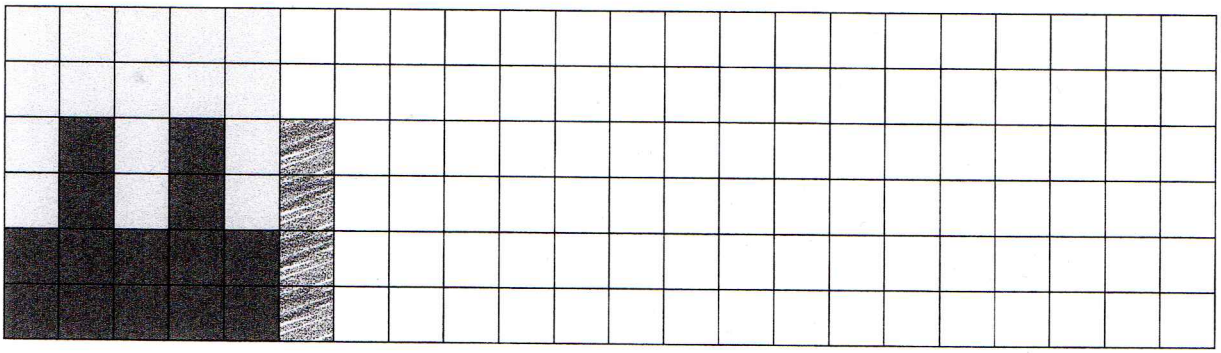

d

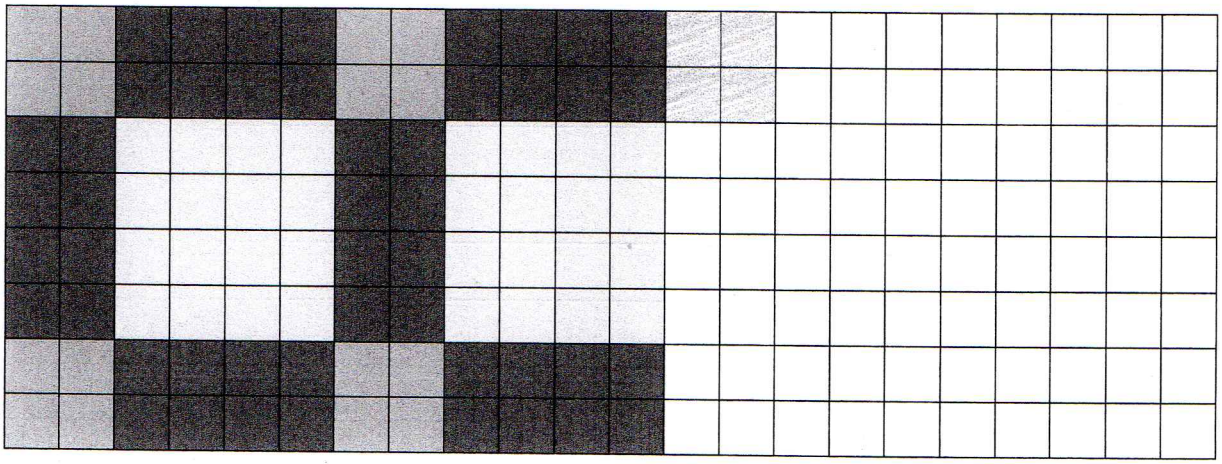

© Mildenberger Verlag · Bestell-Nr. 2506-64

AB 2

Plus- und Malaufgaben

Name: _____

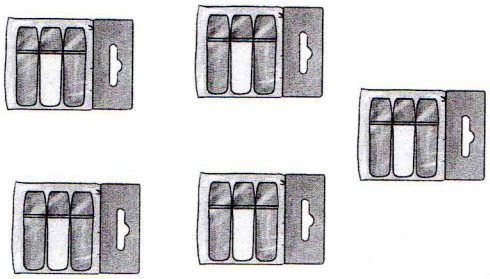

1 Schreibe zu jedem Bild eine passende Plusaufgabe und Malaufgabe und löse sie.

3 + 3 + 3 + 3 + 3 = _____

5 · 3 = _____

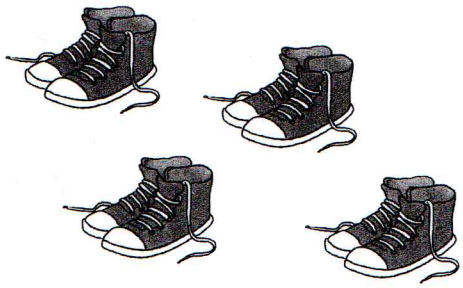

_____

_____

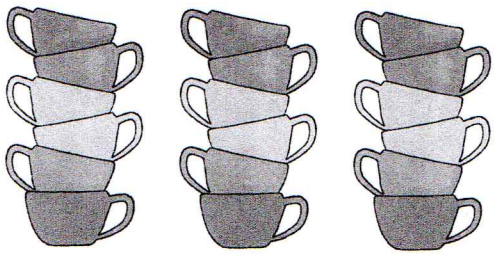

_____

_____

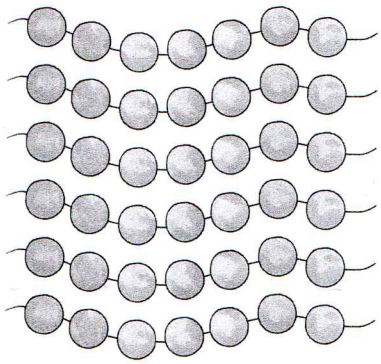

_____

_____

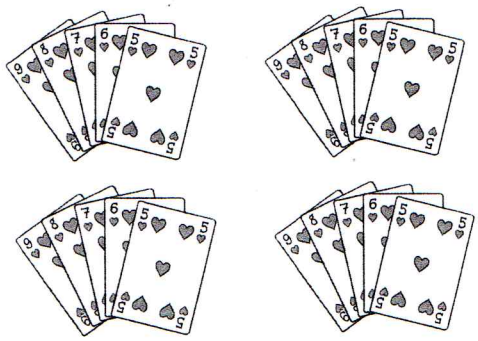

_____

_____

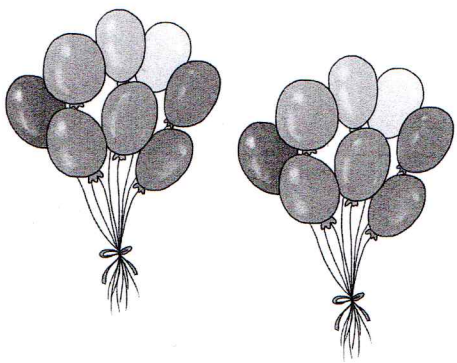

_____

_____

© Mildenberger Verlag · Bestell-Nr. 2506-64

AB 3

Über den Zehner – Plus

Name: _____

1 Rechne zuerst zum Zehner und dann weiter.

a) 17 + 5 = ☐
17 + 3 = _____

b) 48 + 3 = ☐

c) 24 + 9 = ☐

d) 65 + 8 = ☐

e) 36 + 6 = ☐

f) 89 + 5 = ☐

g) 74 + 7 = ☐

h) 53 + 8 = ☐

i) 38 + 9 = ☐

2

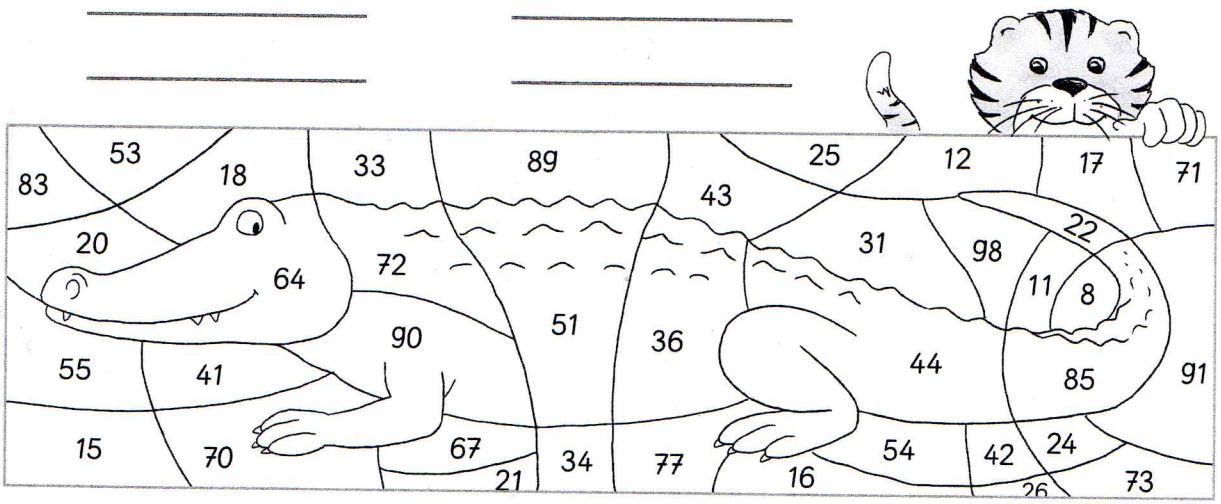

Rechne zuerst bis zum Zehner und dann weiter. Male die Felder mit den Lösungszahlen grün an.

a) 38 + 6 = ☐

b) 64 + 8 = ☐

c) 29 + 7 = ☐

d) 55 + 9 = ☐

e) 47 + 4 = ☐

f) 86 + 4 = ☐

g) 19 + 3 = ☐

h) 78 + 7 = ☐

© Mildenberger Verlag · Bestell-Nr. 2506-64

AB 4

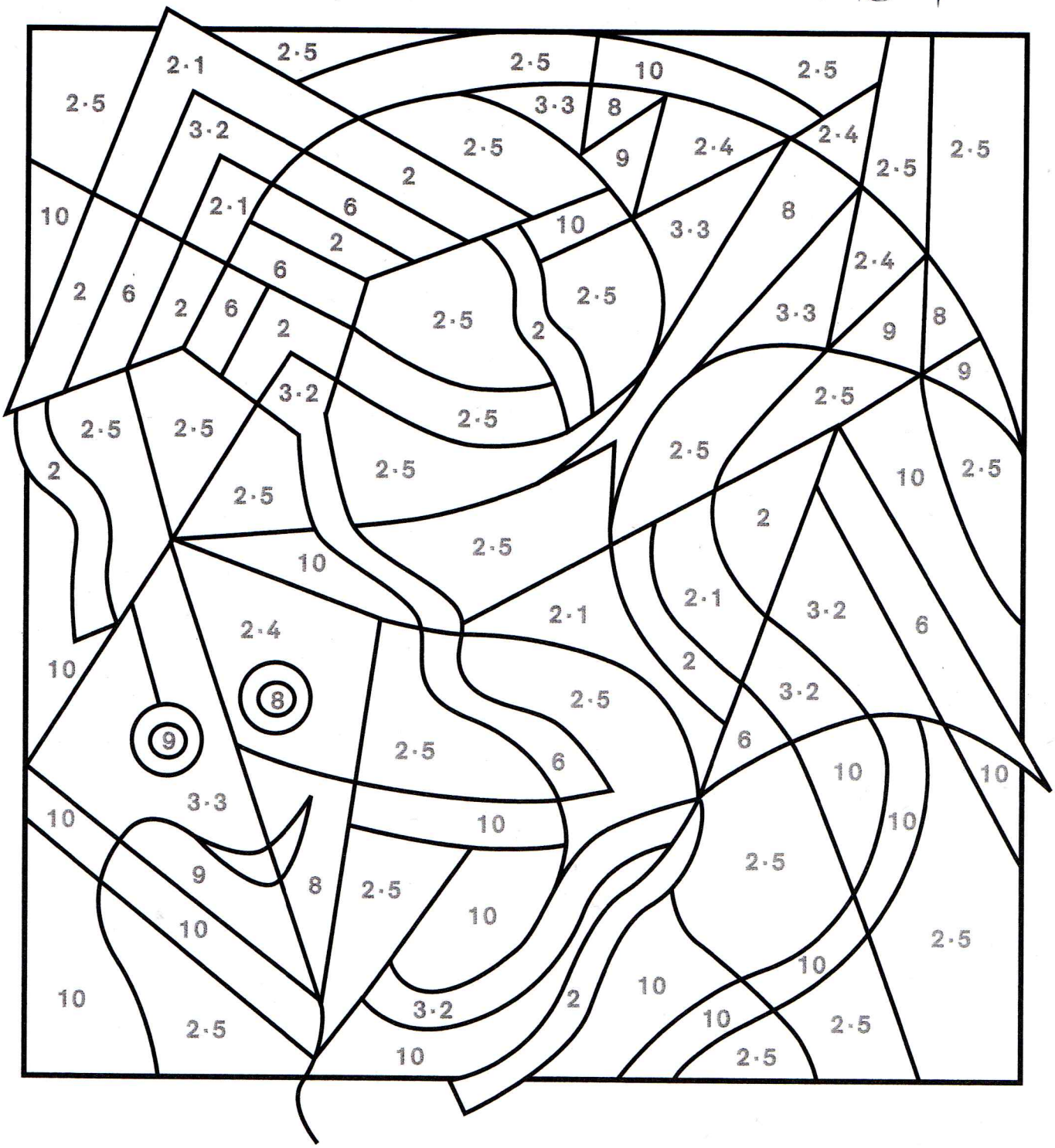

rot: 1 + 1 gelb: 2 + 2 + 2 grün: 3 + 3 + 3 lila: 4 + 4 blau: 5 + 5

Jede der Plusaufgaben kannst du in eine Malaufgabe verwandeln. Finde die passende Malaufgabe im Bild und male die Felder in der richtigen Farbe aus. Nun rechnest du die Aufgaben aus und malst die Felder mit den Ergebniszahlen in der gleichen Farbe aus wie die Aufgabenfelder.